Moderné vzdelávanie pre vedomostnú spoločnosť / Projekt je spolufinancovaný zo zdrojov EÚ

Kód ITMS: 26130130051 číslo zmluvy: OPV/24/2011

Metodicko – pedagogické centrum

Národný projekt

VZDELÁVANÍM PEDAGOGICKÝCH ZAMESTNANCOV K INKLÚZII MARGINALIZOVANÝCH RÓMSKYCH KOMUNÍT

Mgr. Monika Straková

Zázračné čísla

2014

Vydavateľ: Metodicko-pedagogické centrum, Ševčenkova 11, 850 01 Bratislava
Autor UZ: <Mgr. Monika Straková>
Kontakt na autora UZ: <ZŠ Prostějovská 38 Prešov, strakova.monika1@gmail.com>
Názov: **<Zázračné čísla**>
Rok vytvorenia: < 2014>
Oponentský posudok vypracoval: Mgr.Alena VARGOVÁ
ISBN 978-80-565-0752-0

Tento učebný zdroj bol vytvorený z prostriedkov projektu Vzdelávaním pedagogických zamestnancov k inklúzii marginalizovaných rómskych komunít. Projekt je spolufinancovaný zo zdrojov Európskej únie.

Text neprešiel štylistickou ani grafickou úpravou.

Obsah:

Hľadáme a počítame 1

Schované čísla 2

Dokresli daný počet 3

Počítame a zapisujeme 4

Spájame 5

Pozoruj a vyrieš správne 6

Kreslíme obrázky 7

Dokresľujeme do 10 8

Utvárame skupiny 9

Hľadáme a zapisujeme 10

Vyfarbujeme podľa zadania 11

O koľko viac alebo menej 12-13

Porovnávame 14

Sčítavame 15

1.

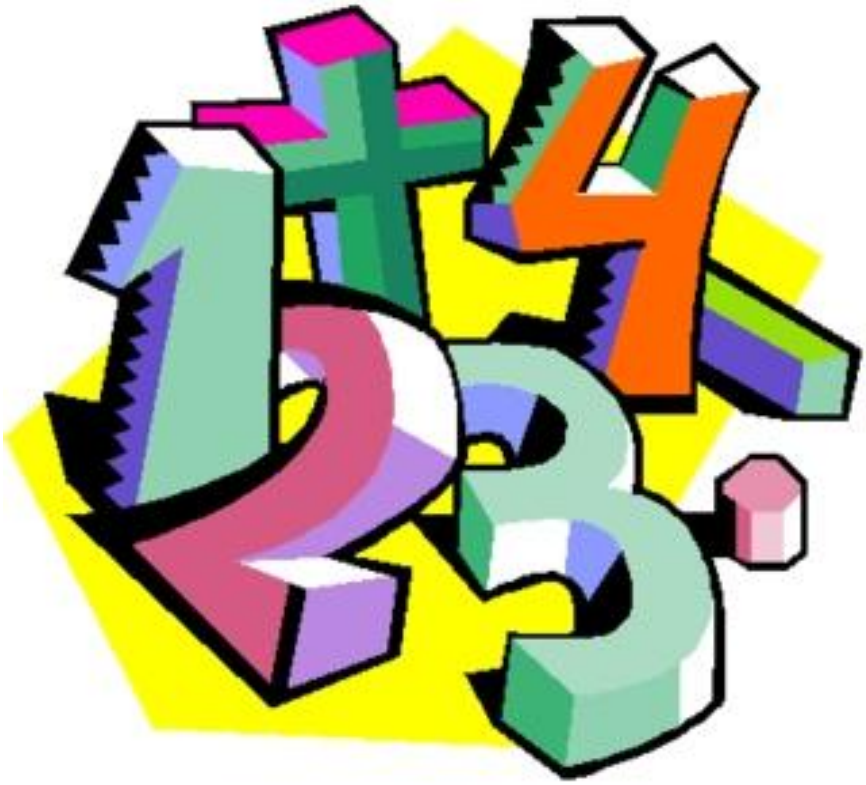

Napíš na čiaru aké čísla vidíš na obrázku.

_____

2.

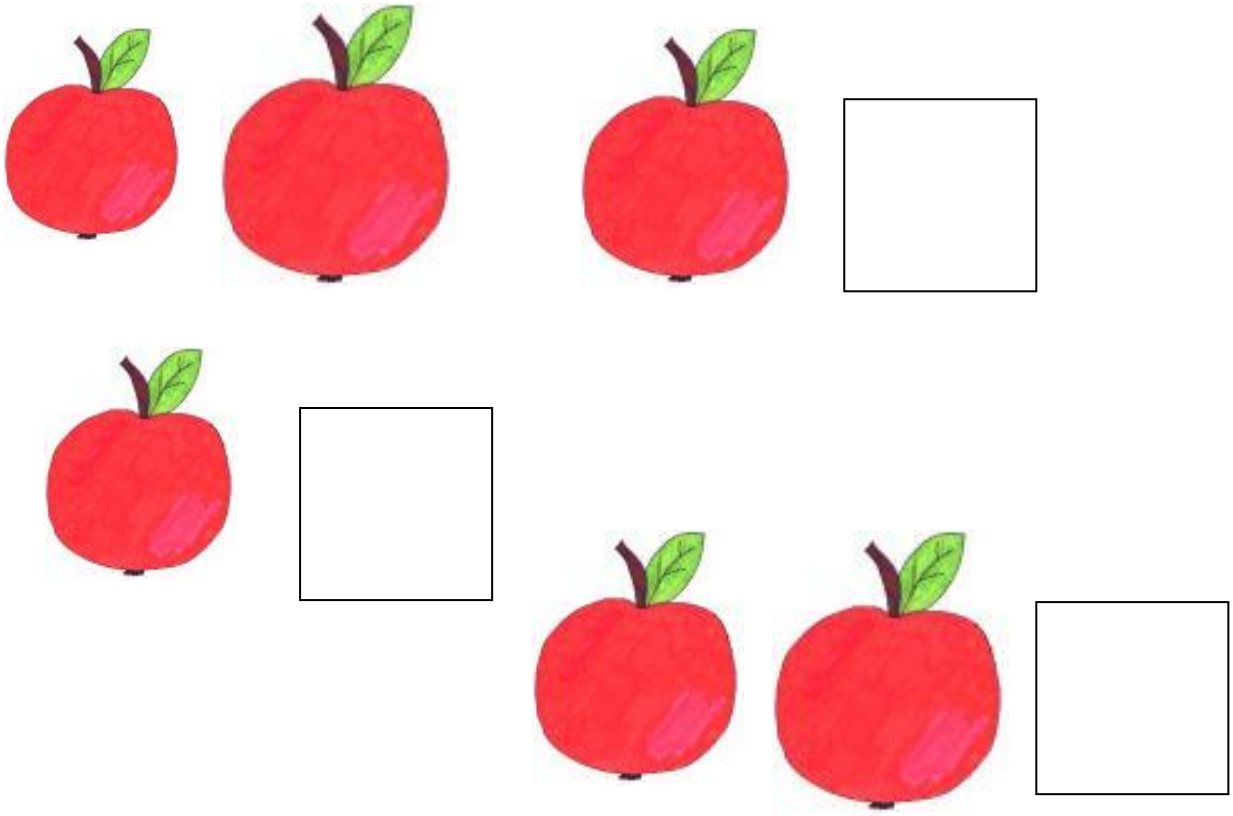

Do okienka napíš počet jabĺk.

3.

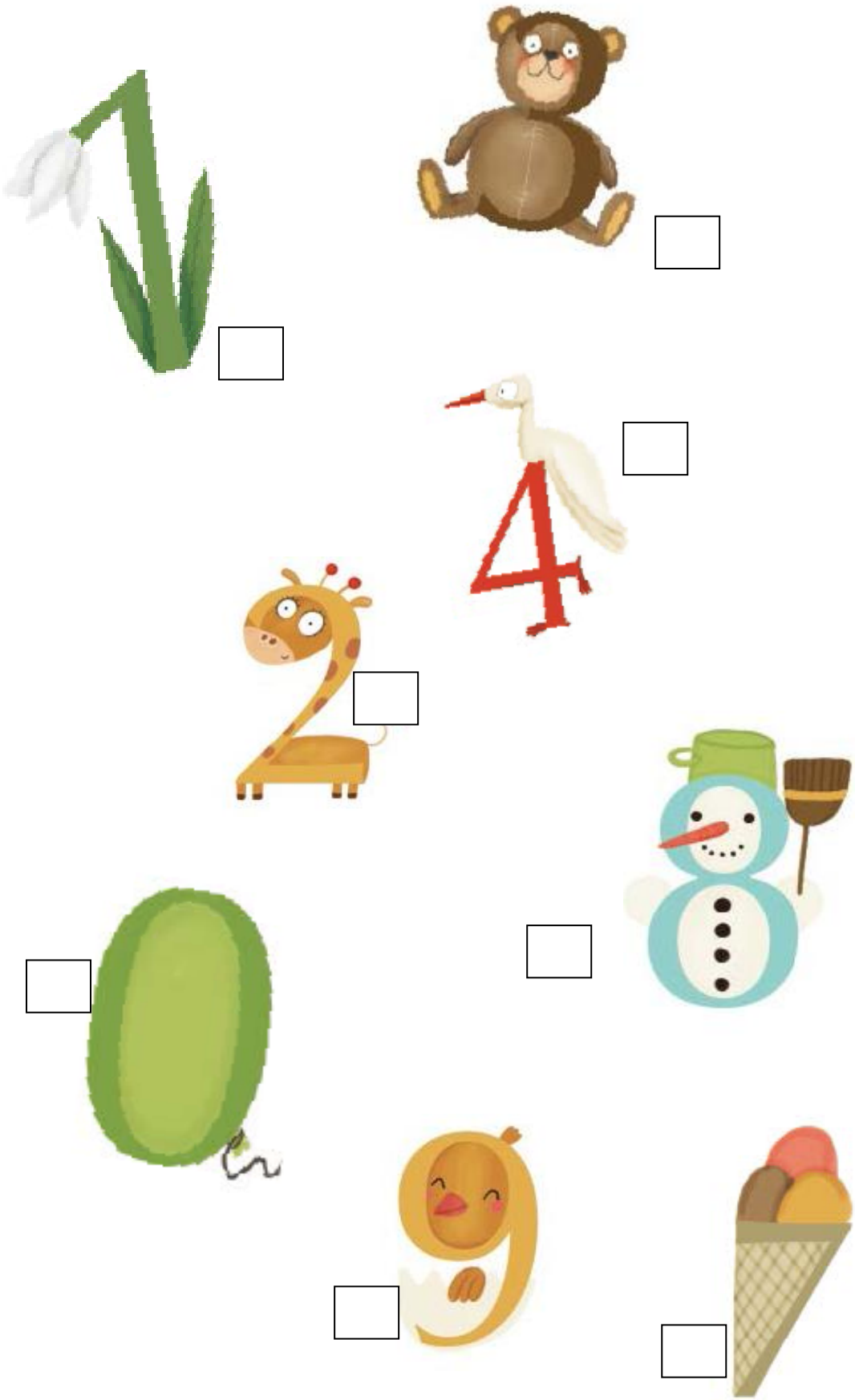

Aké číslo je schované v obrázku? Napíš ho do okienka.

4.

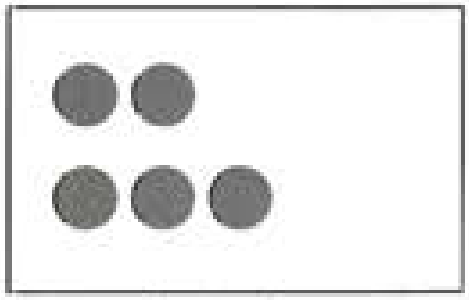

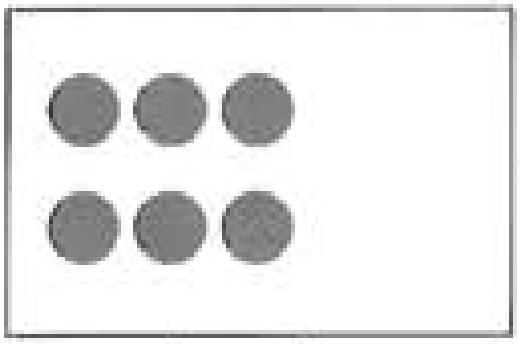

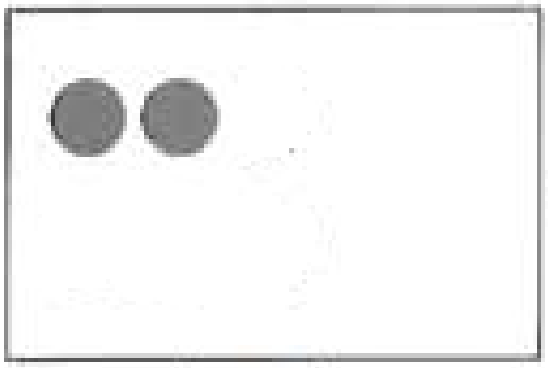

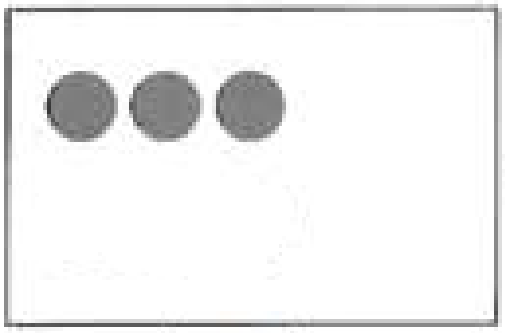

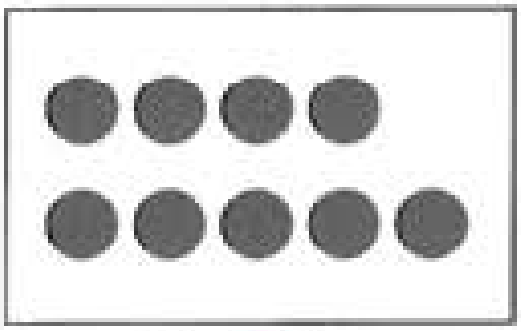

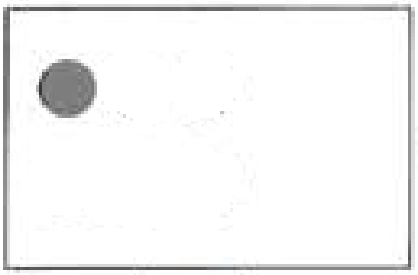

Dokresli do 10.

5.

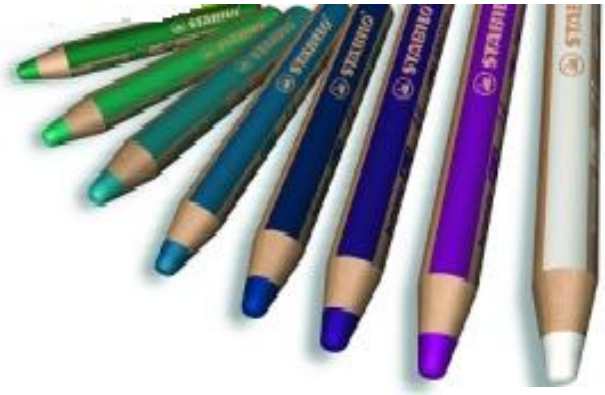

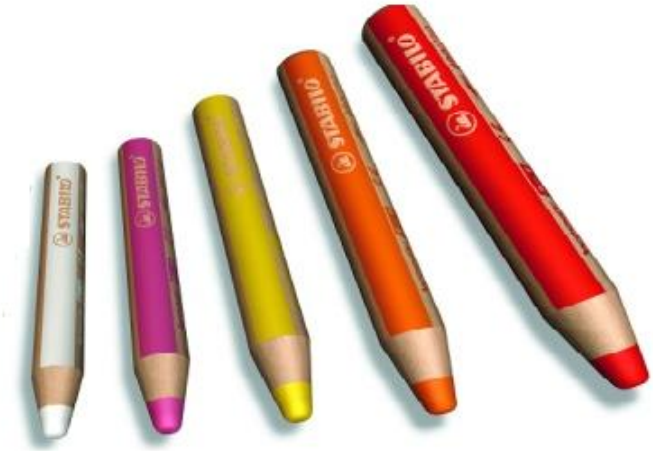

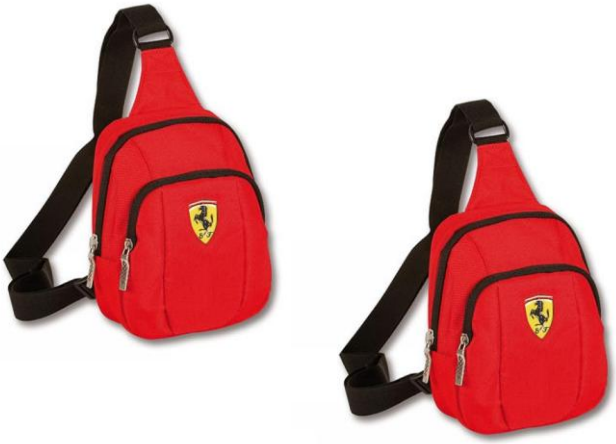

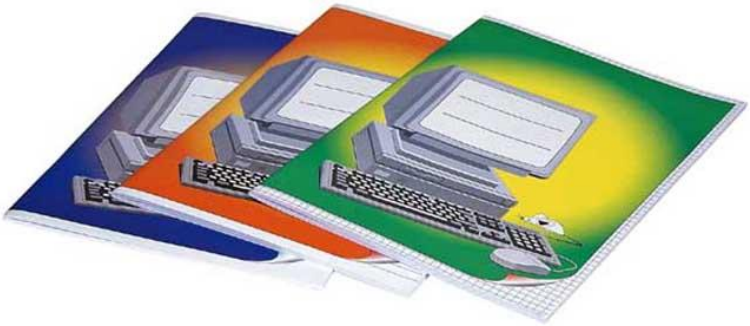

Spočítaj a zapíš číslom.

6.

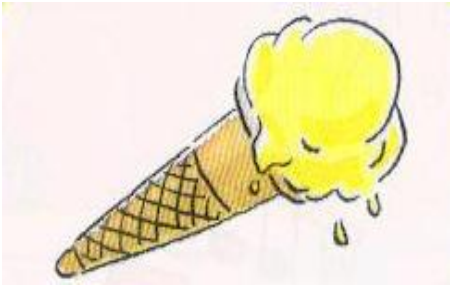

Spoj obrázok k danému číslu.

5

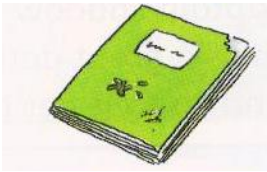

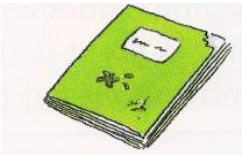

2

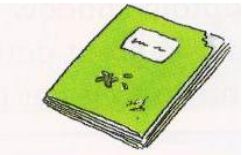

3

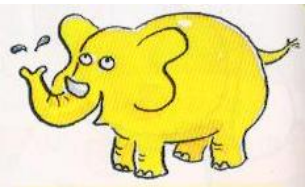

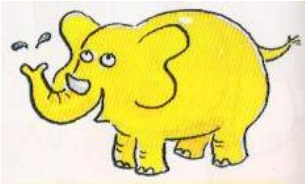

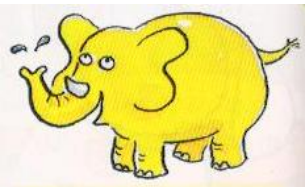

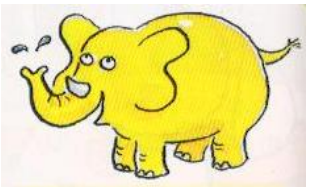

1

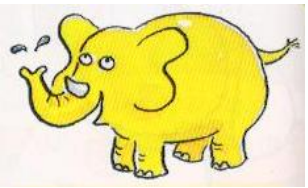

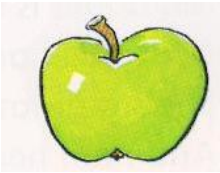

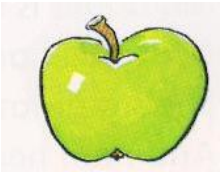

7. Vypočítaj a výsledok zapíš.

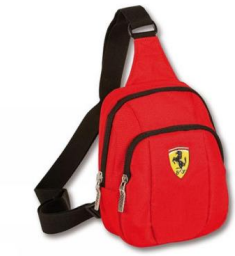

+ =

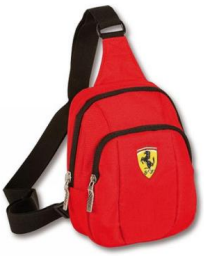

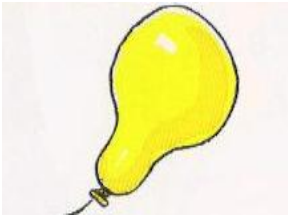

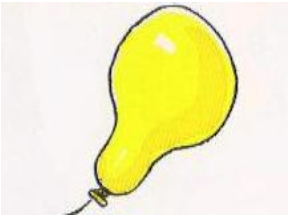

+

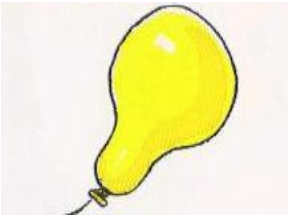

=

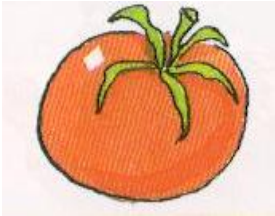

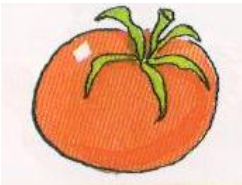

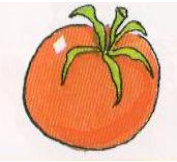

+ =

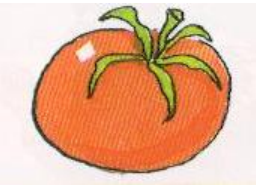

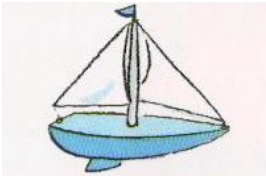

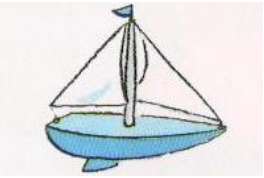

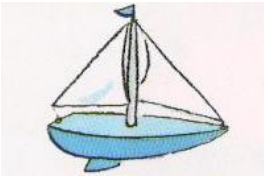

+ =

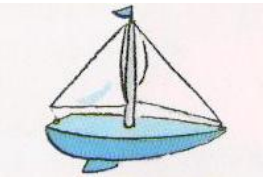

8.

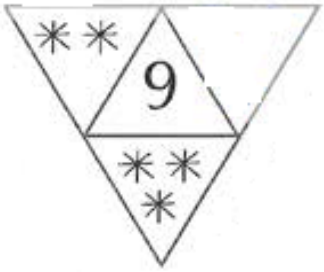

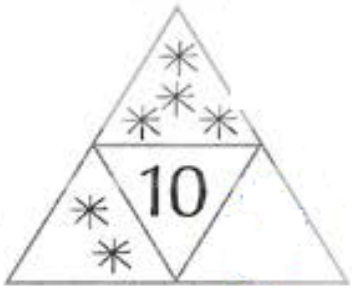

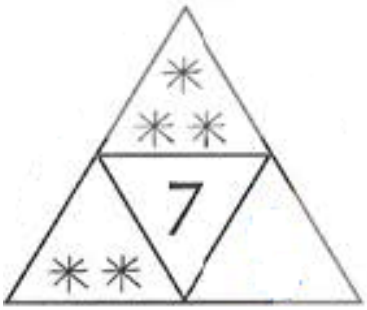

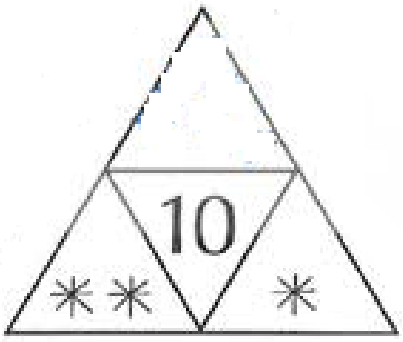

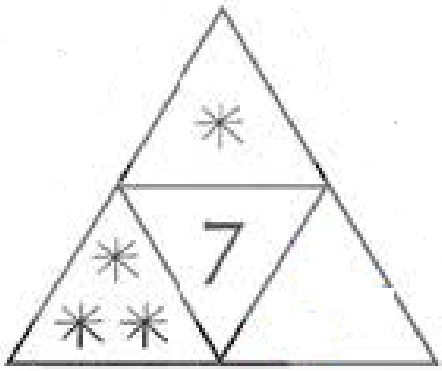

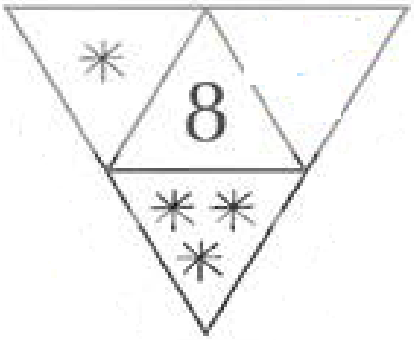

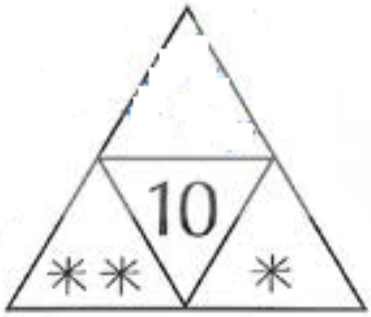

Dokresli vločky do daného počtu.

9.

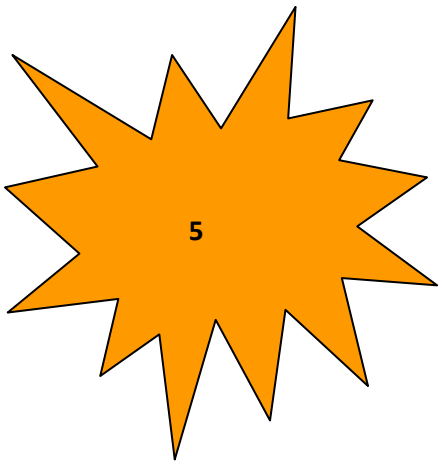

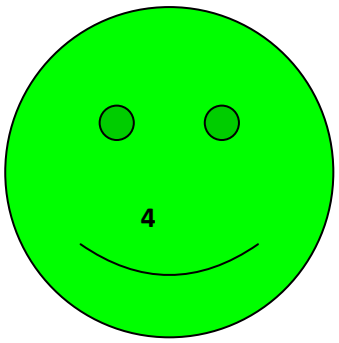

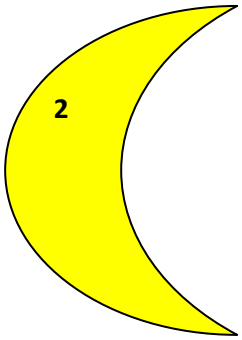

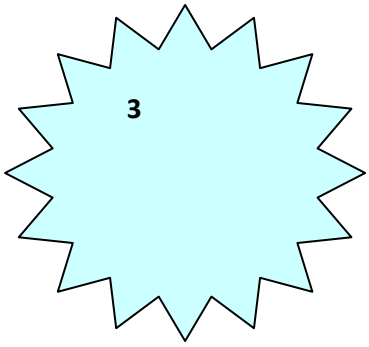

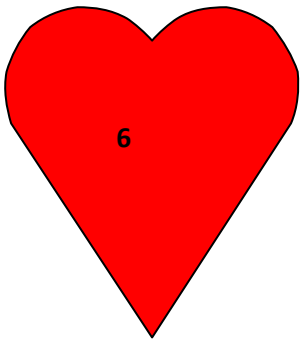

Dokresli podľa zadania.

9. Utvor skupiny prvkov podľa zadania.

po 2

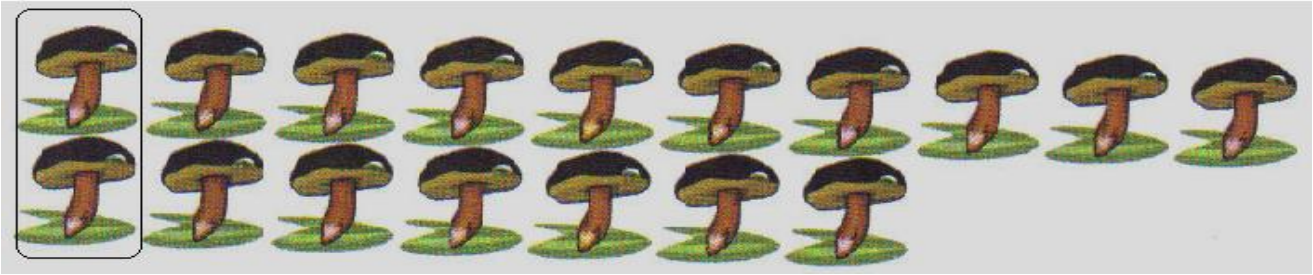

po 3

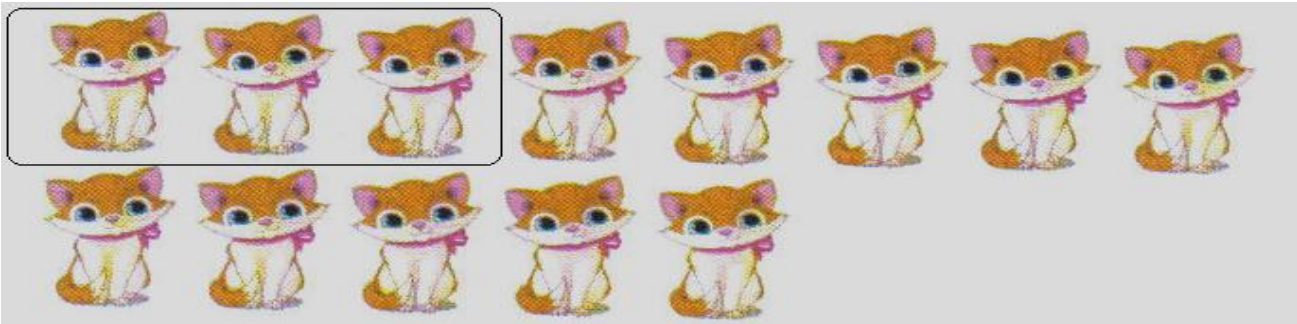

po 5

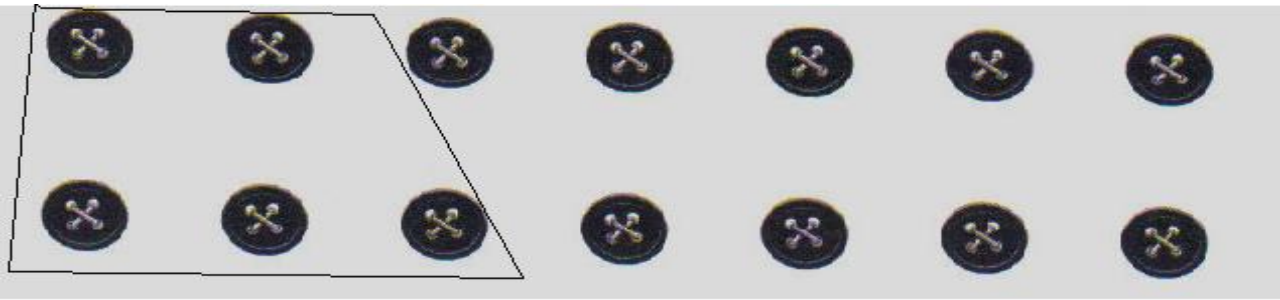

po 4

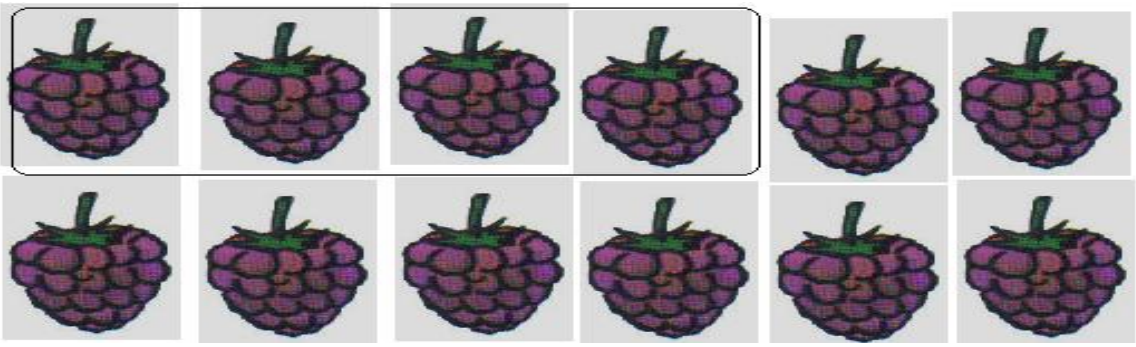

11.

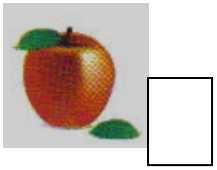

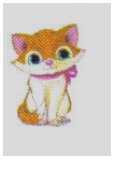

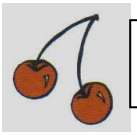

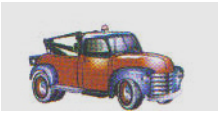

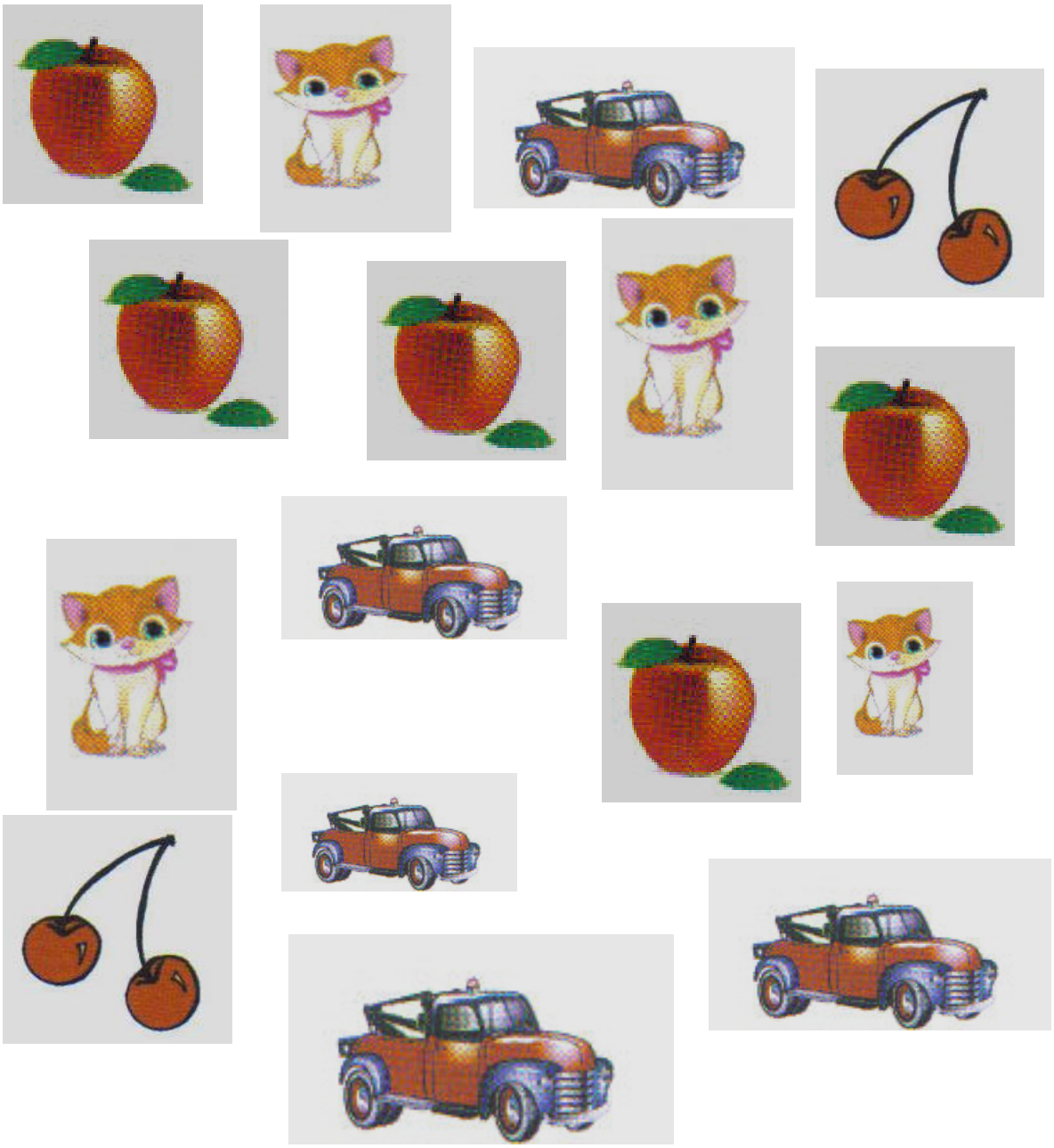

Spočítaj jednotlivé obrázky a zapíš.

12. **Vyfarbi obrázka podľa zadania.**

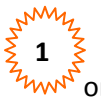

oranžová

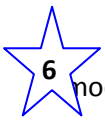

modrá

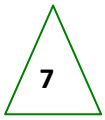

zelená

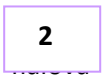

hnedá

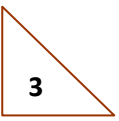

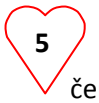

červená

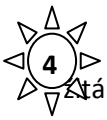

žltá

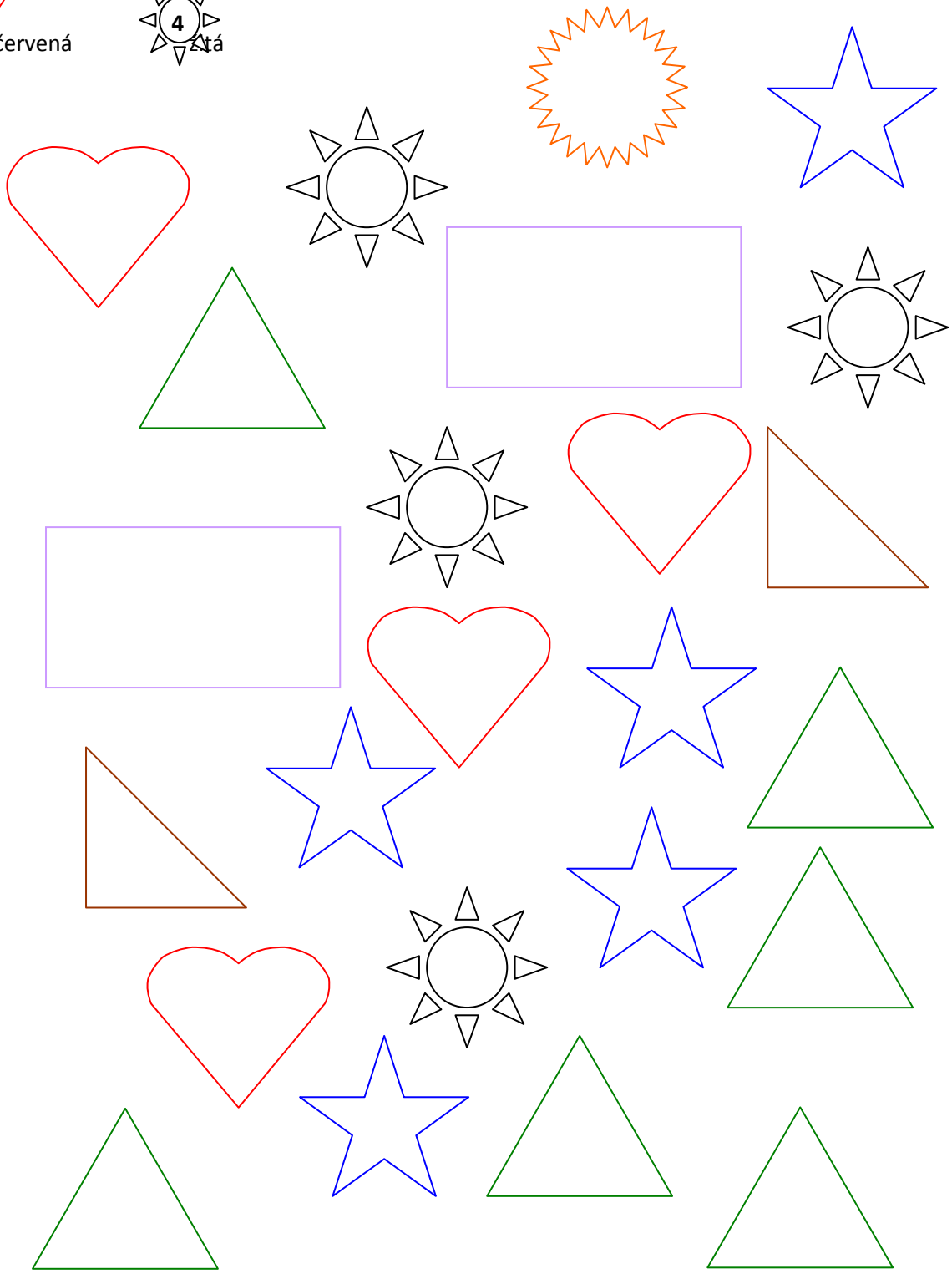

13. **Nakresli obrázky podľa zadania**

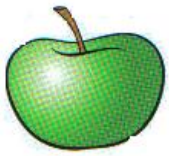

o 2 viac

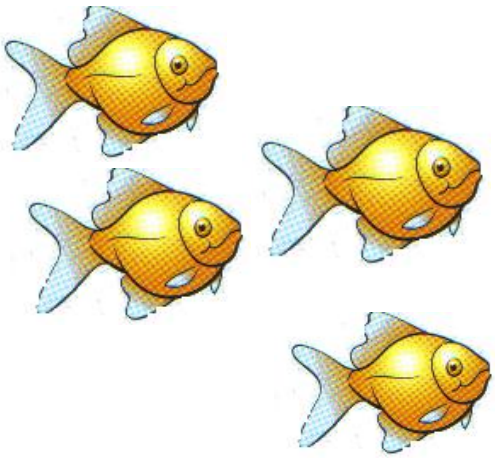

o 1 menej

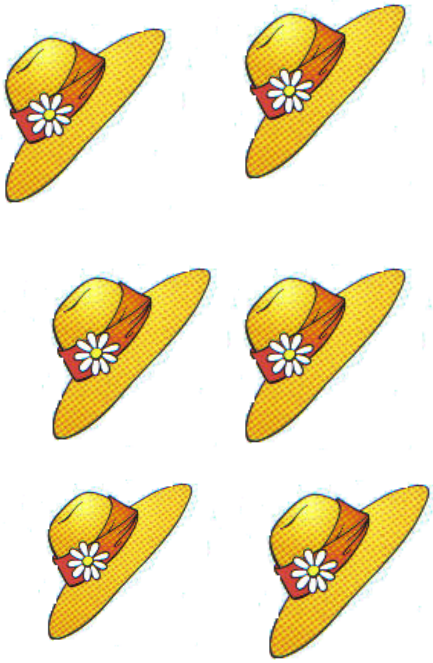

O 3 menej

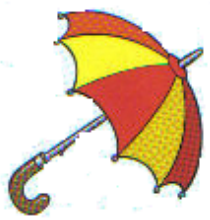

o 4 viac

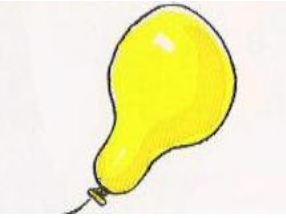

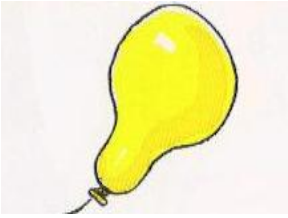

rovnako veľa

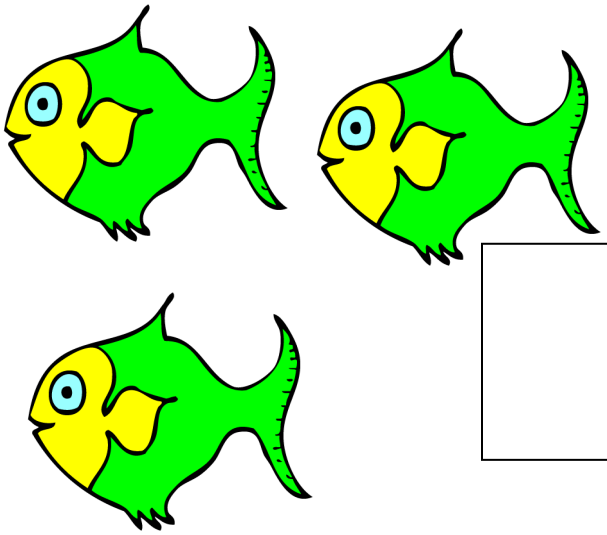

o 2 menej

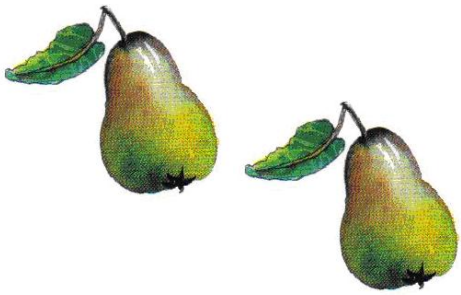

o 2 viac

14. Porovnaj znakmi

a)

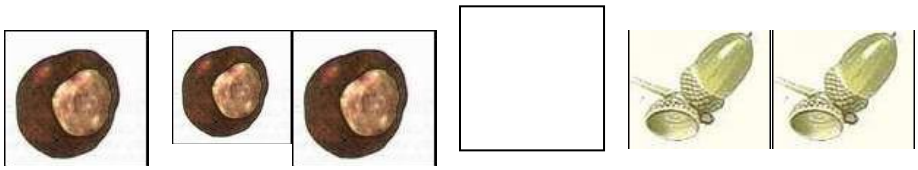

b)

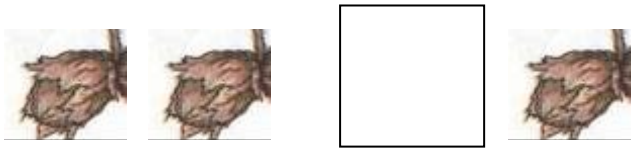

c)

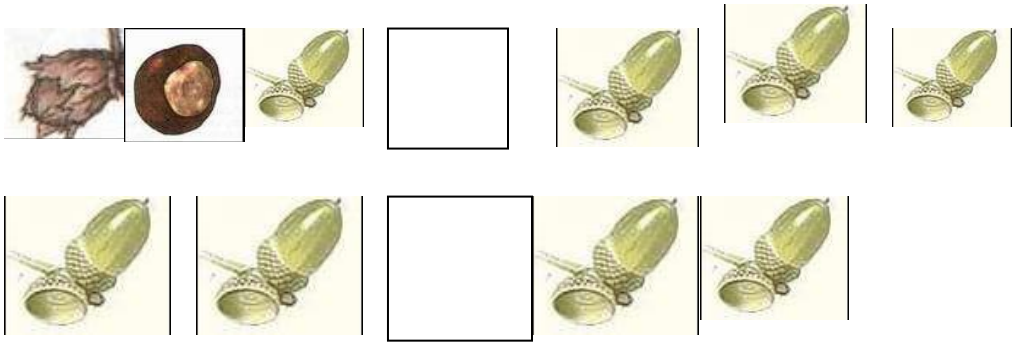

15.

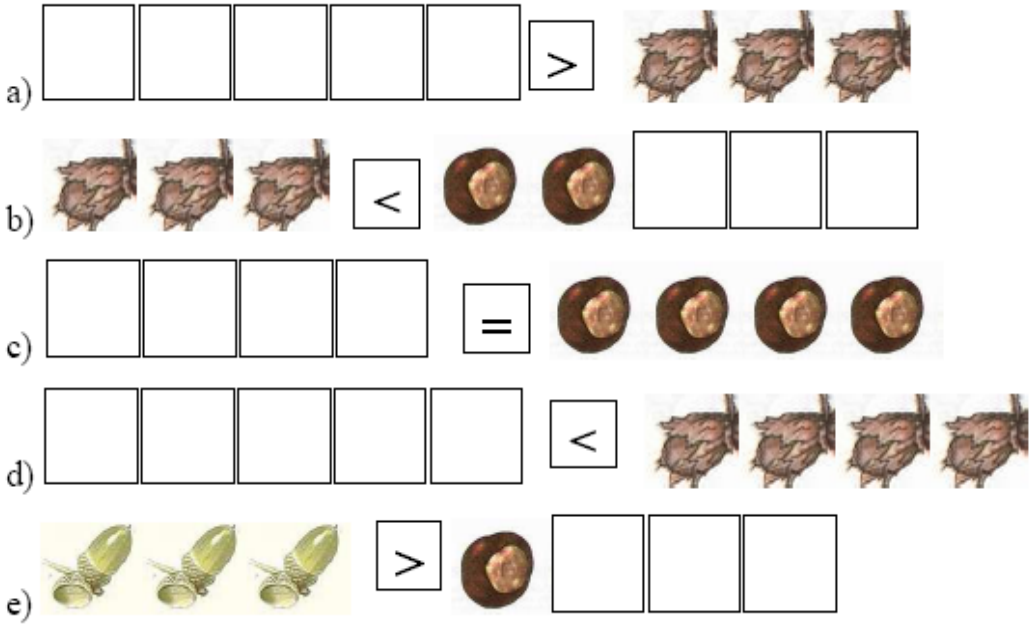

Doplň tak, aby znaky boli pravdivé.

16. Porovnaj a zapíš.

c) 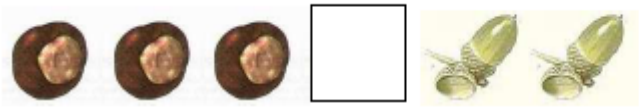

.....

d) 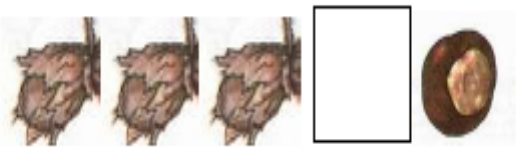

.....

e) 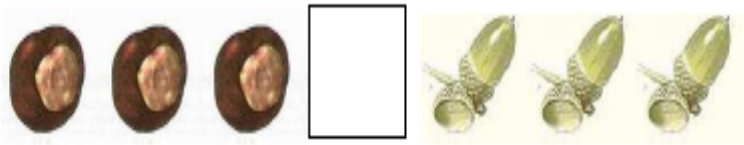

.....

f) 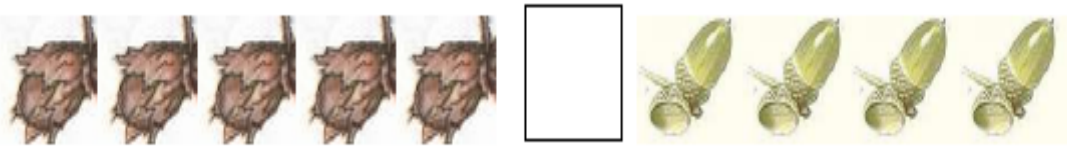